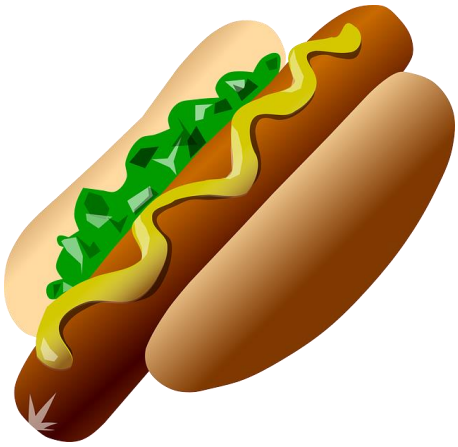

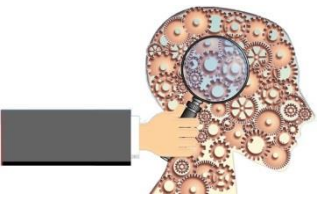

The Case of the Hotdogs!

On Monday, 18 hotdogs were ordered for Friday's fundraiser. On Tuesday, 37 hotdogs were ordered for Friday's fundraiser. How many hotdogs were ordered on Monday and Tuesday? Using pictures, words, numbers and/or symbols, show how you figured it out.

18+37=55

10+30=40

5+5+2+3=15

40+10+5=55

55 hotdogs

Brain Peek:

When looking at my paper, you can easily see

- ☐ My answer.
- ☐ How I figured it out.

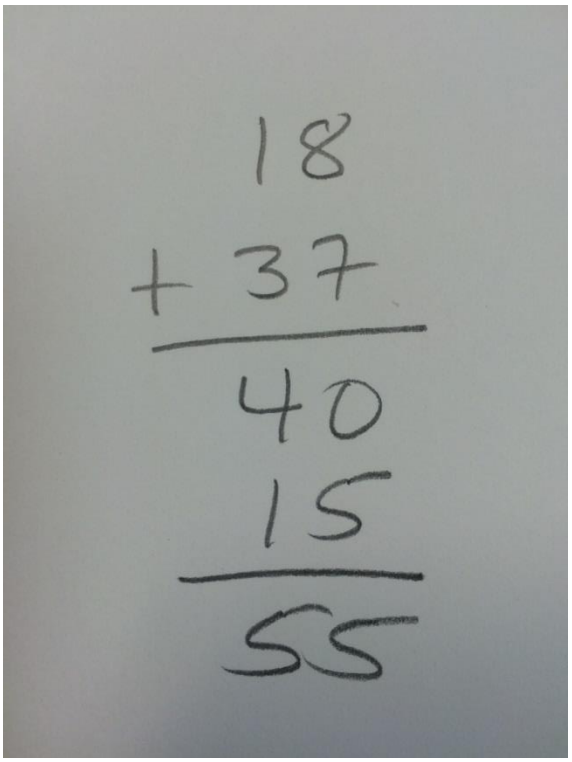

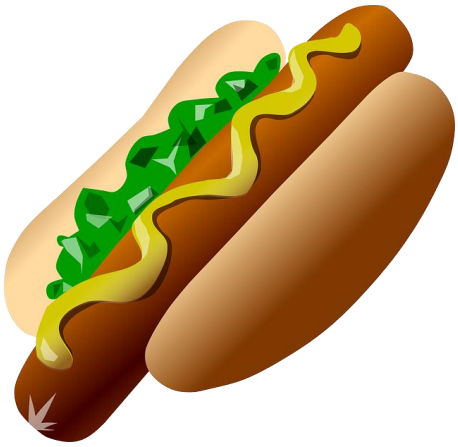

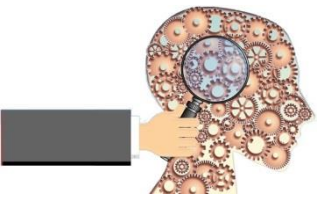

The Case of the Hotdogs!

On Monday, 18 hotdogs were ordered for Friday's fundraiser. On Tuesday, 37 hotdogs were ordered for Friday's fundraiser. How many hotdogs were ordered on Monday and Tuesday? Using pictures, words, numbers and/or symbols, show how you figured it out.

Brain Peek:

When looking at my paper, you can easily see

- ☐ My answer.
- ☐ How I figured it out.